NAME _____ DATE _____

FINDING NUMBERS BY CONVERSION

Conversion of ones into tens and tens into hundreds by using place value charts.

1) i) Tell the value of the following numbers.

a)

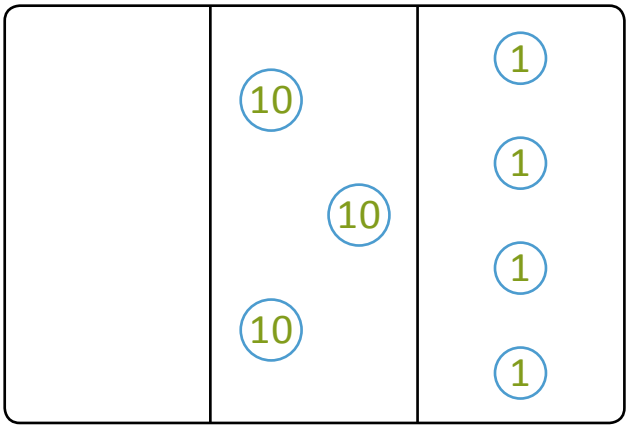

b)

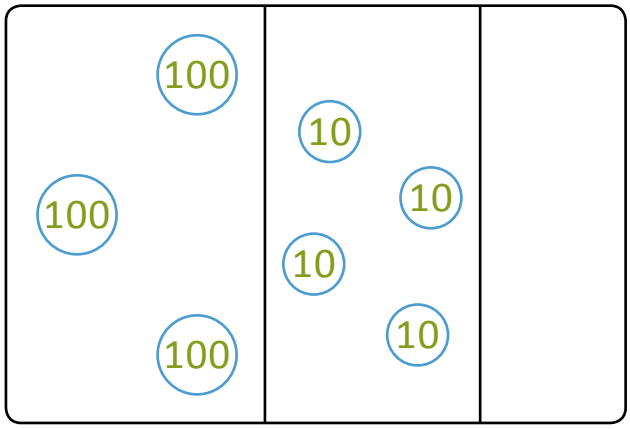

a) ____ b) _____

ii) Fill in the sentences below to tell about the change from 34 to 340.

I changed _____ to _____.

I changed _____ to _____.

2) i) Tell the value of the following numbers.

a)

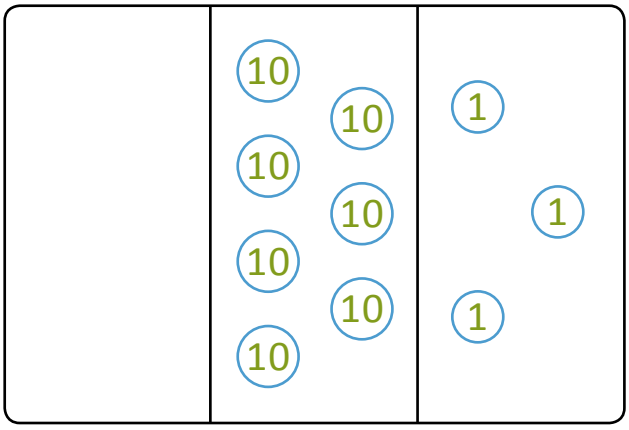

b)

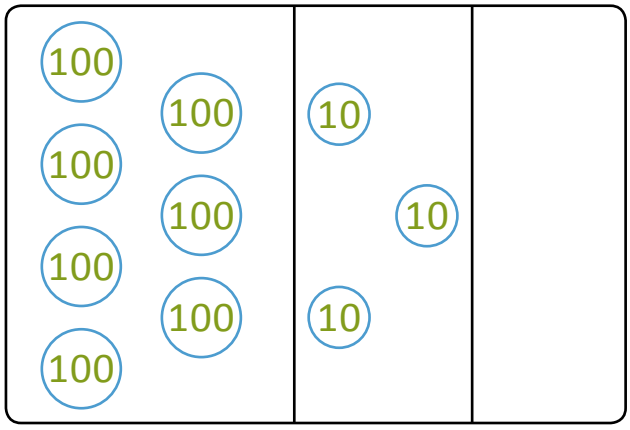

a) ____ b) _____

ii) Fill in the sentences below to tell about the change from 73 to 730.

I changed _____ to _____.

I changed _____ to _____.

edubuzzkids.com © 2013. All Rights Reserved.